Name:
Group B
Result:

1. [3 *points*]

Solve the following inequalities:

(a) $x^2 + 6 \geqslant 5x$

(b) $3x^2 < 2x$

(c) $\dfrac{2x-3}{x+2} > 1$

2. [2 *points*]

Let $f(x) = x^2 - 4x + 11$.

(a) Write $f(x)$ in the vertex form.

(b) Hence state the minimum value of $f(x)$.

3. [2 *points*]

Sketch the graph of $y = (4 - x)(x + 2)$. Clearly indicate the axes intercepts and the position of the vertex.

4. [2 *points*]

Given that the equation:

$$x^2 + 5kx + 4k^2 - 3k = 0$$

has two distinct real solutions, find the possible values of k, where $k \in \mathbb{R}$.

5. [3 *points*]

Solve the simultaneous equations:

$$\begin{cases} y = x^2 - 2x + 2 \\ 4x - y = 7 \end{cases}$$

6. [4 *points*]

Find the equation of the quadratic given its graph:

(a)

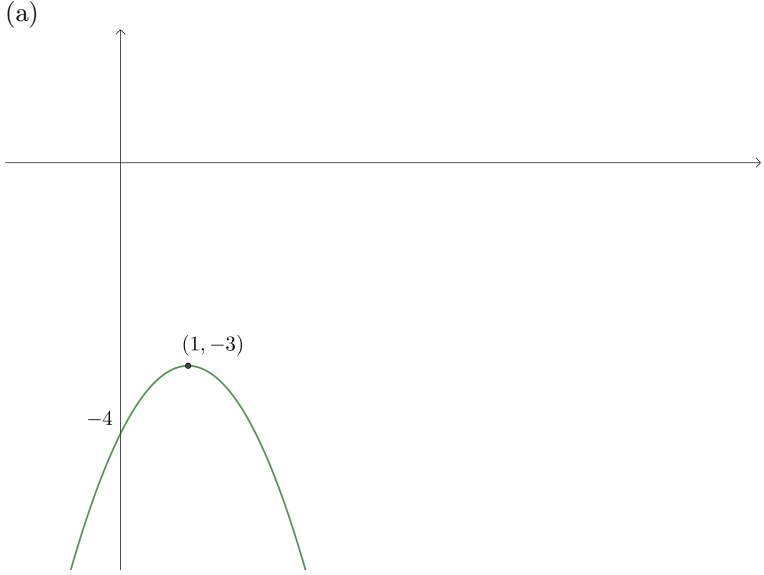

(b)

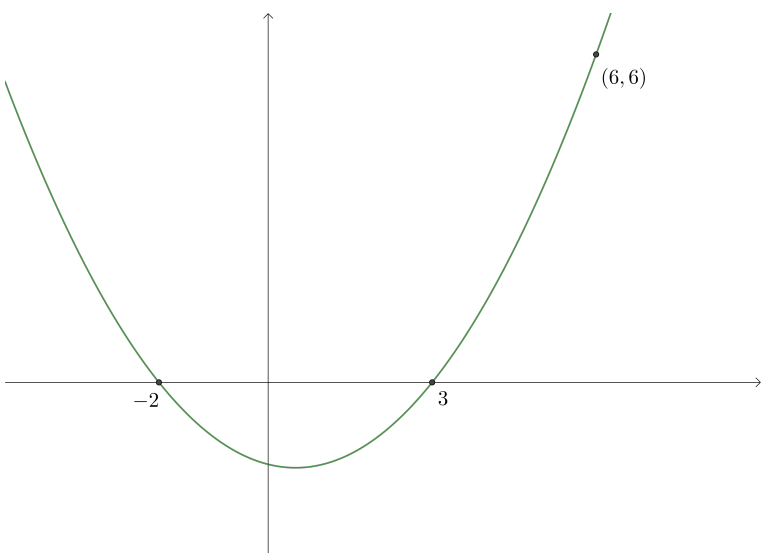

7.

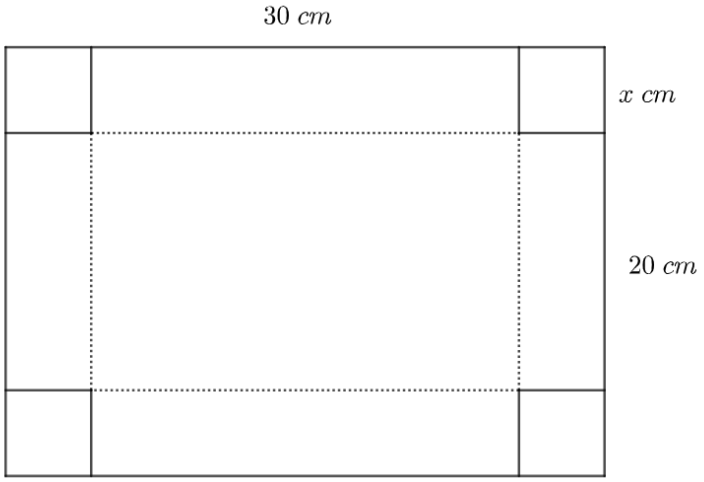

[4 *points*]

A rectangular piece of paper has a length of 30 cm and a width of 20 cm. A square of side length x cm has been removed from each corner of the piece . The paper has then been folded along the dotted lines to form an open box.

(a) Show that lateral surface area of the outside of the box is given by:

$$A(x) = 100x - 8x^2$$

(b) For what value of x is the lateral surface area maximal? Find this maximal area.